Name Date

3D SHAPE PROPERTIES SHEET 1

For each shape, write down the number of faces, edges and vertices it has. If you are not sure, can you find or make an example of the shape to have a look at.

Remember:

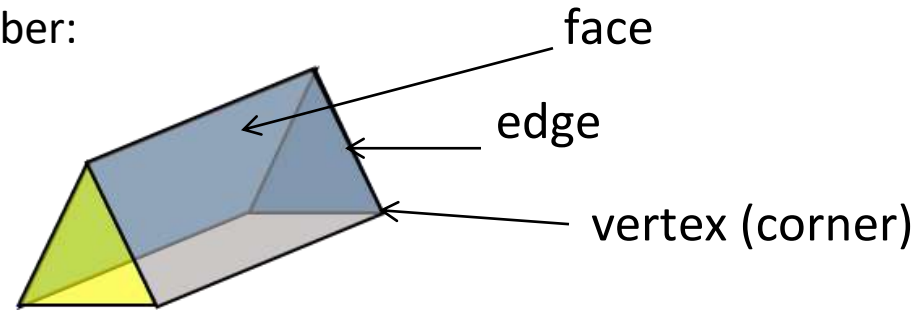

A triangular prism has 5 faces,
9 edges and
6 vertices.

Shape	Properties
Name of shape: _____ 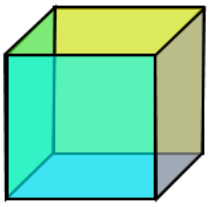	Faces: Edges: Vertices:
Name of shape: _____ 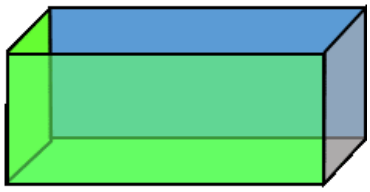	Faces: Edges: Vertices:

Name Date

3D SHAPE PROPERTIES SHEET 1 ANSWERS

Shape	Properties
Name of shape: cube 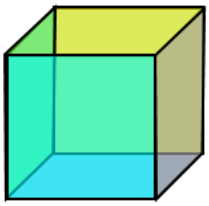	Faces: 6 Edges: 12 Vertices: 8
Name of shape: cuboid 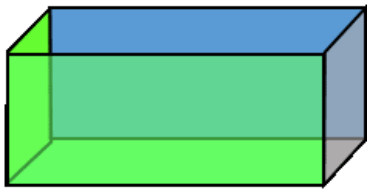	Faces: 6 Edges: 12 Vertices: 8