Naming Fractions Name:

Determine which letter best describes the shaded portion.

1)

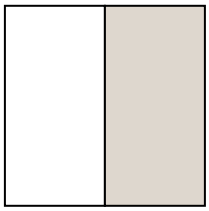

A. two halves
B. three-fourths
C. one half

2)

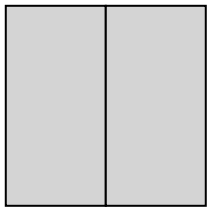

A. one half
B. three quarters
C. two halves

3)

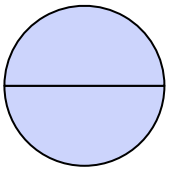

A. two halves
B. two-fourths
C. one-fourth

4)

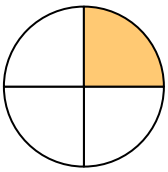

A. four-fourths
B. two quarters
C. one-fourth

5)

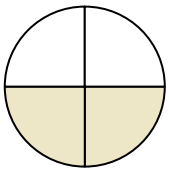

A. three quarters
B. one-fourth
C. two-fourths

6)

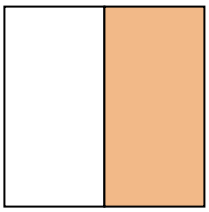

A. one quarter
B. two halves
C. one half

7)

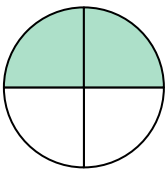

A. two quarters
B. three quarters
C. two halves

8)

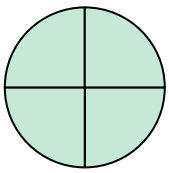

A. one quarter
B. two-fourths
C. four-fourths

9)

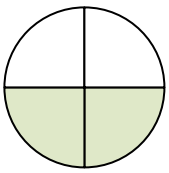

A. two halves
B. two-fourths
C. one quarter

10)

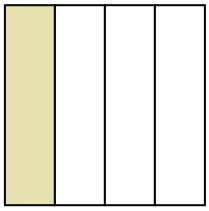

A. one quarter
B. two halves
C. four-fourths

11)

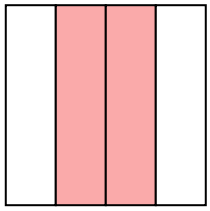

A. one-fourth
B. two quarters
C. four quarters

12)

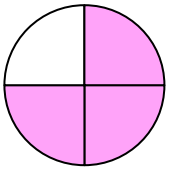

A. one-fourth
B. three-fourths
C. four quarters

Answers

1. _____
2. _____
3. _____
4. _____
5. _____
6. _____
7. _____
8. _____
9. _____
10. _____
11. _____
12. _____

1-10	92	83	75	67	58	50	42	33	25	17
11-12	8	0								

Naming Fractions

Name: **Answer Key**

Determine which letter best describes the shaded portion.

1)

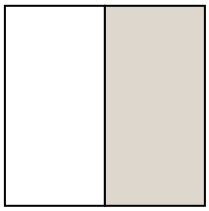

A. two halves
B. three-fourths
C. one half

2)

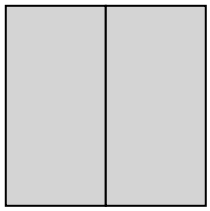

A. one half
B. three quarters
C. two halves

3)

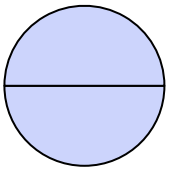

A. two halves
B. two-fourths
C. one-fourth

4)

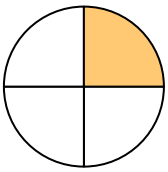

A. four-fourths
B. two quarters
C. one-fourth

5)

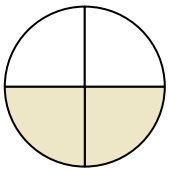

A. three quarters
B. one-fourth
C. two-fourths

6)

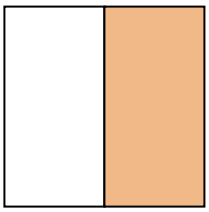

A. one quarter
B. two halves
C. one half

7)

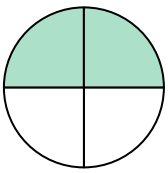

A. two quarters
B. three quarters
C. two halves

8)

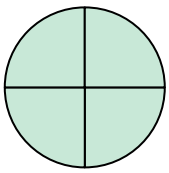

A. one quarter
B. two-fourths
C. four-fourths

9)

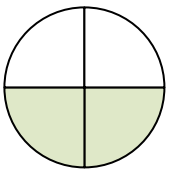

A. two halves
B. two-fourths
C. one quarter

10)

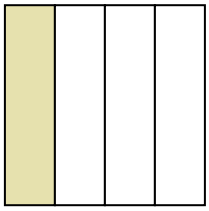

A. one quarter
B. two halves
C. four-fourths

11)

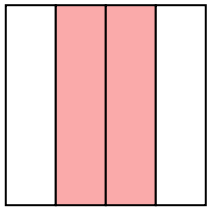

A. one-fourth
B. two quarters
C. four quarters

12)

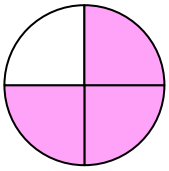

A. one-fourth
B. three-fourths
C. four quarters

Answers

1. C
2. C
3. A
4. C
5. C
6. C
7. A
8. C
9. B
10. A
11. B
12. B

1-10	92	83	75	67	58	50	42	33	25	17
11-12	8	0								